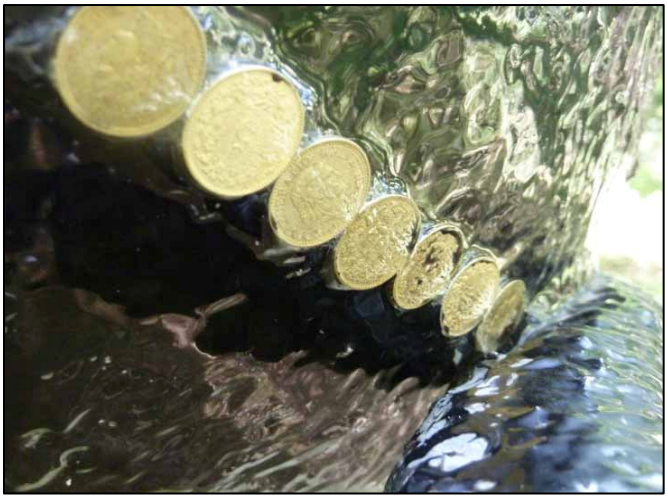

1

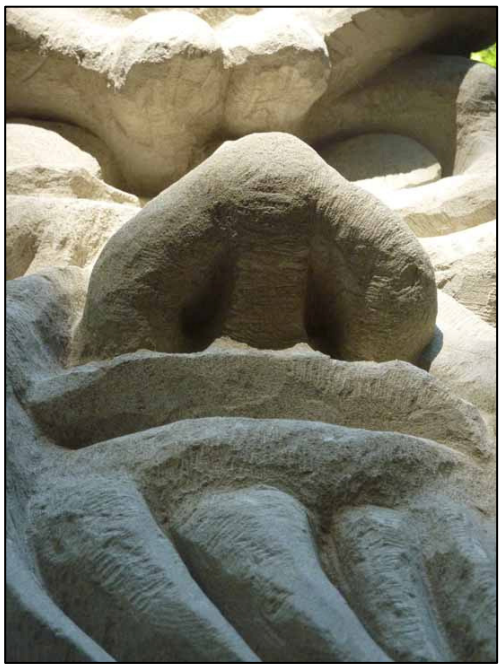

2

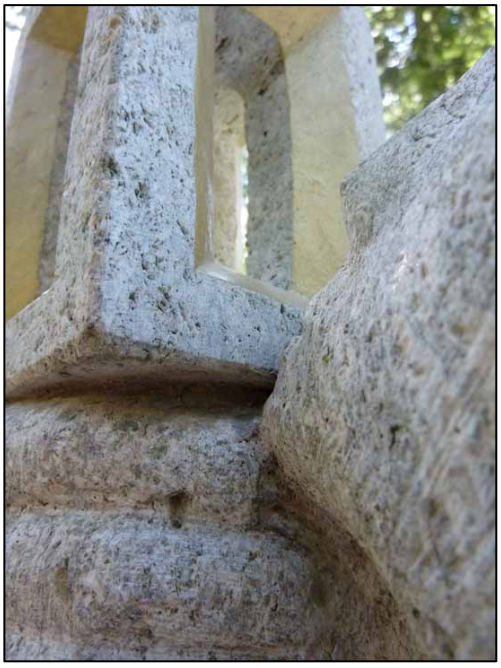

3

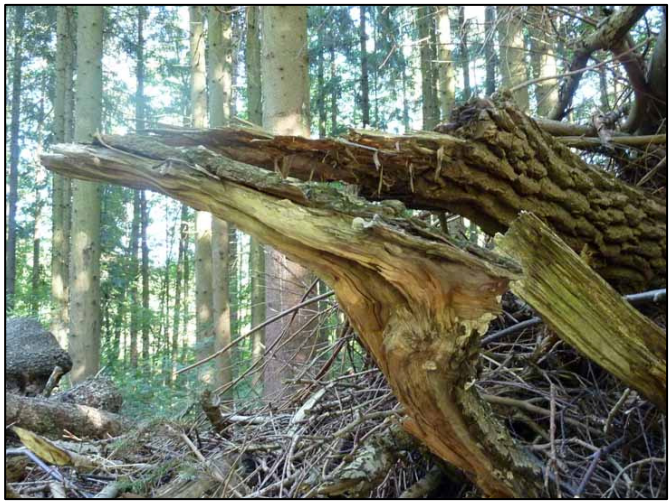

4

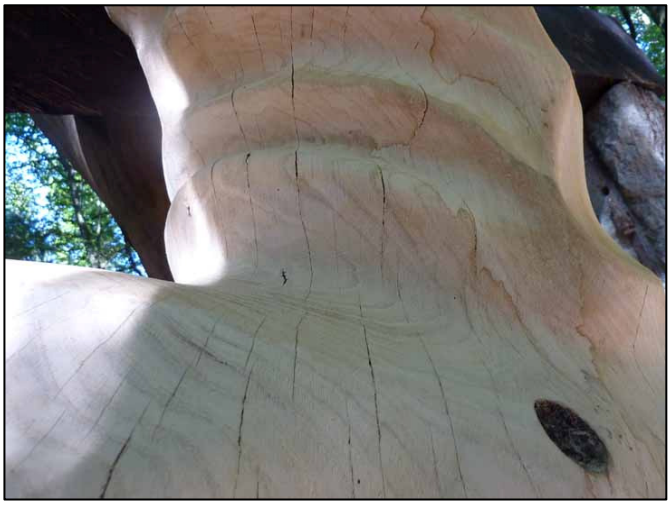

5

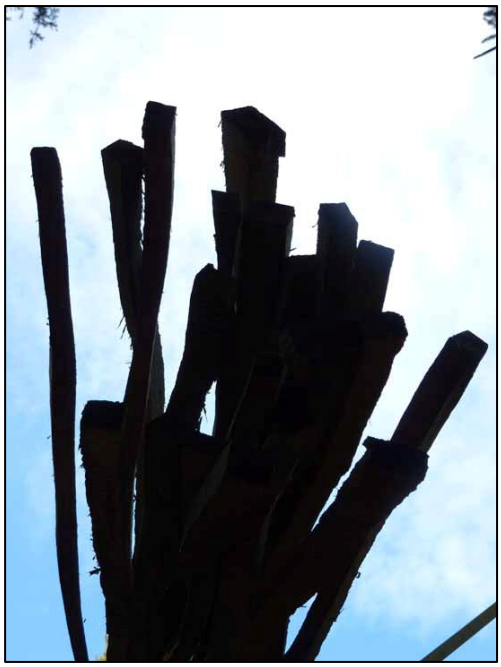

6

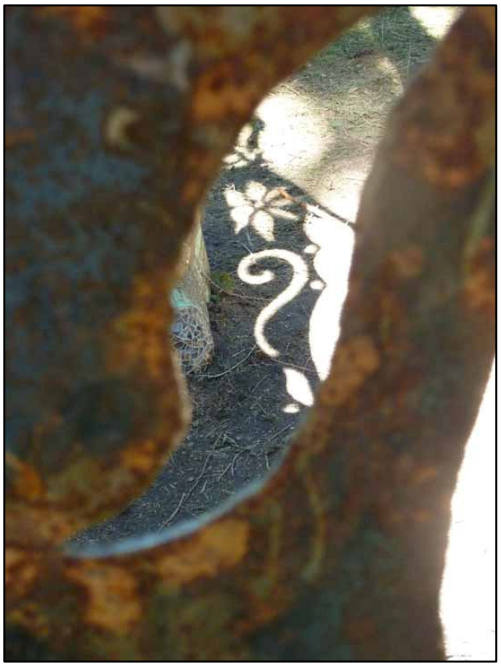

7

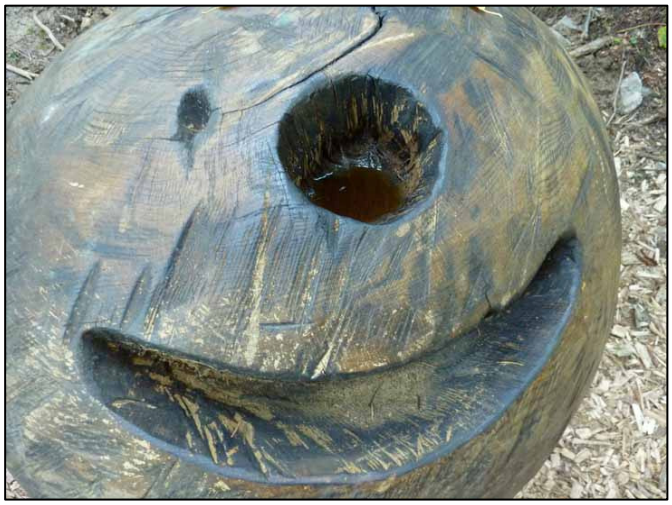

8

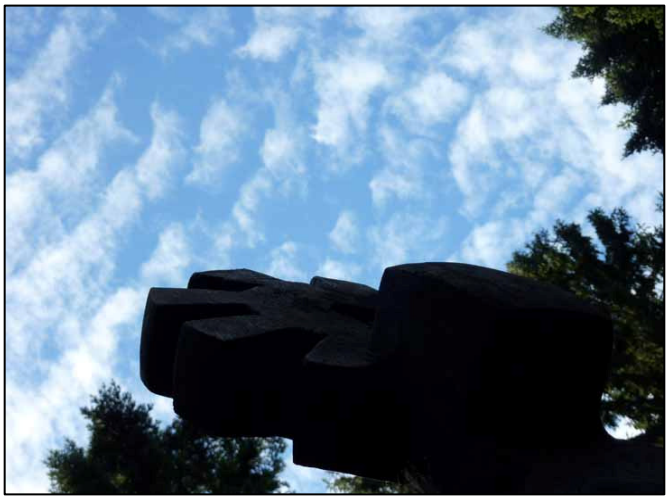

9

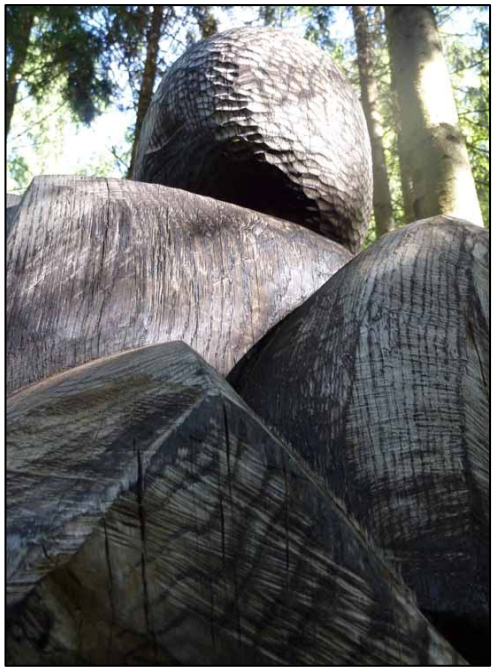

10

Welcher Bildausschnitt gehört zu welcher Sage?

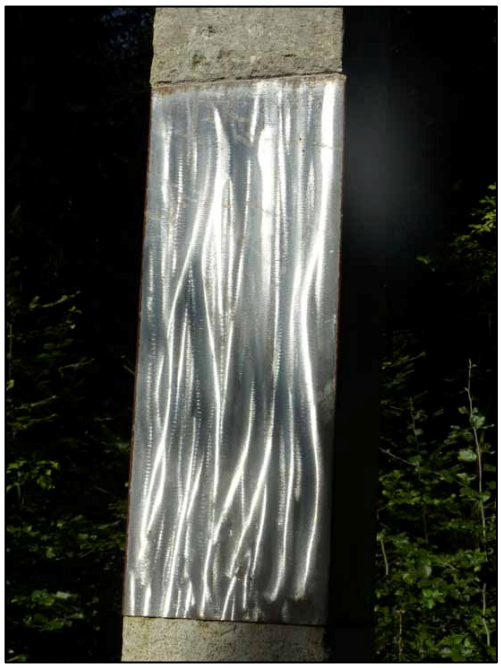

11

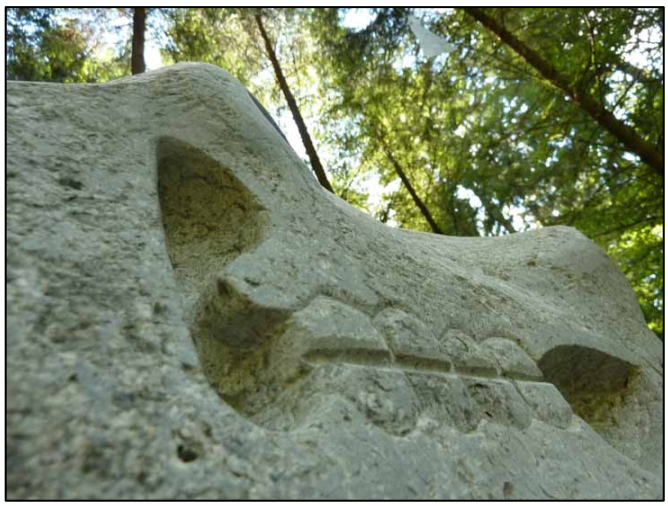

12